THE VILLAGE
INTERNATIONAL SCHOOL
"We Nurture Dreams"

Question bank
Grade 1- Maths
Chapter 9- Measurements

Questions

1.

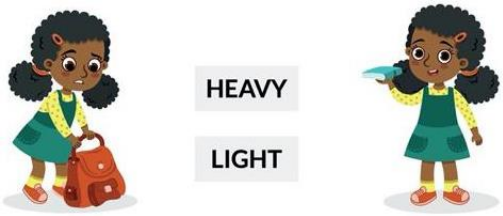

Match the picture with the suitable words.

2. Fill in the blanks.

   a) The whale is the ---------- animal. (heaviest/lightest)

   b) The frog is the ---------- animal. (heaviest/lightest)

   c) My school bag is _____ (heavier / lighter) than my pencil box.

3.

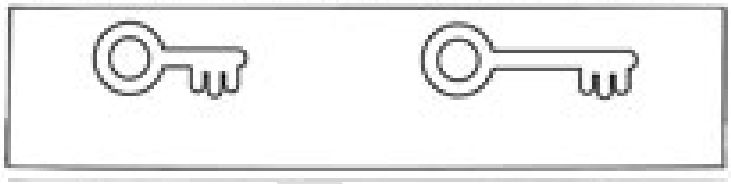

Circle the longest object and cross the shortest object.

4.

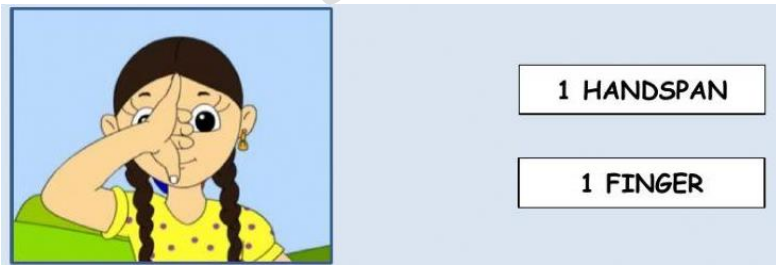

Select the correct option.

5.

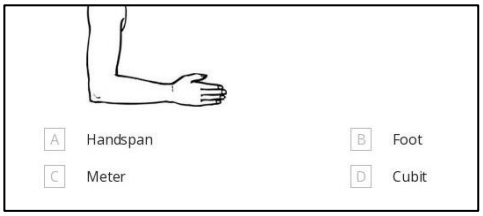

What is the length from elbow to fingers called?

6.

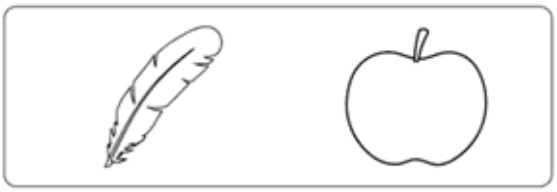

Circle the image that is heavier.

7.

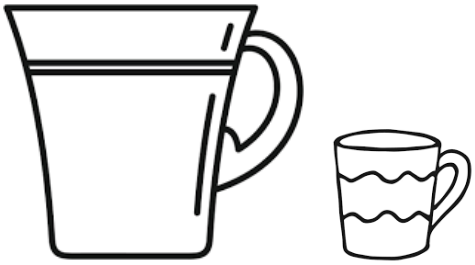

Which of these will have less water in it when fully filled?

8.

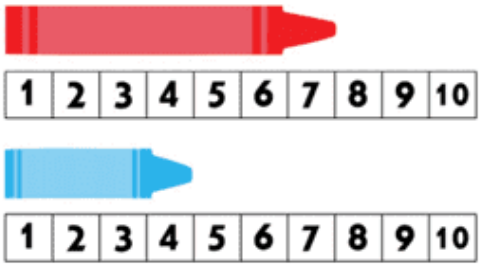

Measure the length of each crayons and colour the boxes to match the right height.

9. Count the number of non standard units needed to measure each object.

a)

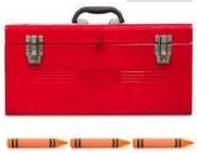

The toolkit is _____ crayons long.

b)

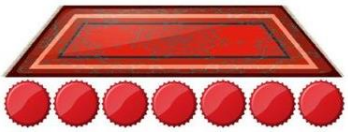

The rug is _____ bottle caps long.

10. The bucket can hold ---------- water than the mug. (more/least).